## PLNT3140 INTRODUCTORY CYTOGENETICS 2016 FINAL EXAMINATION

Wednesday January 11, 2017 Time: 12:30 - 14:30 Location: Engineering E2-130, Seats 1 -27

Answer any combination of questions totaling to <u>exactly</u> 100 points. If you answer questions totaling more than 100 points, answers will be discarded at random until the total points equal 100. There are 12 questions to choose from, totaling 120 points. This exam is worth 35% of the final grade.

Ways to write a readable and concise answer:

i. Just answer the question. Save time by specifically addressing what is asked. Don't give irrelevant background if it doesn't contribute to the question that was asked.

ii. Avoid stream of consciousness. Plan your answer by organizing your key points, and then write a concise, coherent answer. Make your point once, clearly, rather than repeating the same thing several times with no new information.

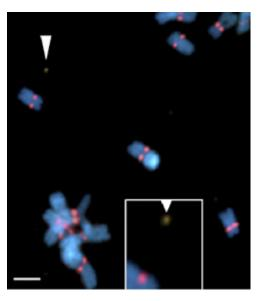
iii. Point form, diagrams, tables, bar graphs, figures are welcome. Often they get the point across more clearly than a long paragraph.

iv. Your writing must be legible. If I can't read it, I can't give you any credit.

1. (10 points) We have spent a lot of time describing how chromosomal abnormalities such as translocations, inversions, deletions and duplications can help drive speciation, through their effects on pairing at meiosis.

Describe a mechanism by which amplification or deletion of middle-repetitive sequence familes might also create reproductive barriers between populations within a species.

2. (10 points) In the accompanying figure, the arrow points to an MMC artificial chromosome in  $T_0$  maize plants, visualized using Fluorescent In-situ Hybridization (FISH). To prove that these chromosomes are stably-inherited like naturally-occurring chromosomes, this transgenic line was selfed for two generations. If the chromosome was stably-inherited, draw the expected FISH results as seen in the  $T_2$  generation. (Just draw the MMC, and not the natural chromosomes.)



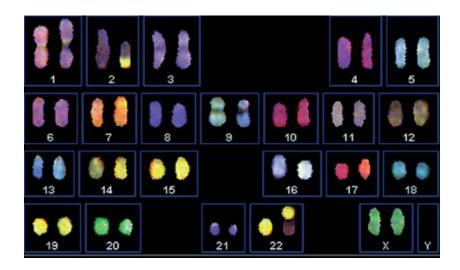
3. (5 points) Explain the concept of microsynteny, in the context of comparing genomes between two related species.

4. (15 points)

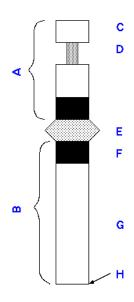
- a) State in one sentence the Hardy-Weinberg law.
- b) Briefly describe any four of the components of evolution discussed in class.

5. (5 points) Unequal crossing over can generate in a single step both a deletion and a duplication. Draw a simple diagram to illustrate the mechanism by which this occurs.

6. (10 points) The spectral karyotype below shows a set of human chromosomes. What sex is the person from which the chromosomes were imaged? What is the other important finding that is apparent from this data?



7. (10 points) What is the term for the diagram at right? For A - H, name each part.



8. (15 points) In a cross between two *Arabidopsis* lines, A and B, a map of one chromosome was constructed using a set of co-dominant markers. An excerpt of the mapping data for this cross is shown in panel I. At each locus, the marker is scored as being homozygous for the allele from parent A, homozygous for the allele from parent B, or heterozygous. The order of loci shown in the table corresponds to the order of those loci on the chromosome.

a) What is the predicted ratio for seeing A, H or B, at any given locus?

b) In cross II, parent A was crossed with another *Arabidopsis* line, C. Thus, the expected phenotypes would be either A, H or C. In this cross, the mapping data look similar to that found in cross I. However, all loci distal to g3883 exhibit only the A phenotype, in all progeny. What is a simple explanation for this result?

c) Based on your answer to b, how could you test your hypothesis?

I. A x B		II. A x	II. A x C			
	segregating progeny>		segregating progeny>			
marker/		marker/	marker/			
map posn.		map pos	map posn.			
g6844	ННАААААВННВАААНВННННАВНННАВВАННВНАННВААННА	g6844	ННАААААСННСАААНСННННАСНННАССАННСНАННСААННА			
g3843	ННАААААВННВАААНВННННАВНННАНВАННВНАННВААВАА	g3843	ННАААААСННСАААНСННННАСНННАНСАННСНАННСААСАА			
g2616	ННААНННВННВАААНВНННАВННННННВВНВННАНННННН	g2616	ННААНННСННСАААНСНННАСННННННССНСННАНННННН			
m210	ННАННВНННННАААННВНННАННАНАНННААВННАНВНАВАА	m210	ННАННСНННННАААННСНННАННАНАНННААСННАНСНАСАА			
g6837	ННААВННАНВННВААНВНННАННАНАНННААВННАНВНАВАА	g6837	ННААСННАНСННСААНСНННАННАНАНННААСННАНСНАСАА			
g10086	АНННААНННАНВННВАННННАННАНАНННААНННАНВННВАВ	g10086	АНННААНННАНСННСАННННАННАНАНННААНННАНСННСАС			
g4564a	НААННВНННННАААННВНННАННАНАНННААНННААВННВАА	q4564a	НААННСНННННАААННСНННАННАНАНННААНННАНСННСАА			
g3845	НАНННВНННАНААААНВННАНВАНАНННААНННАНВНННАНН	g3845	НАНННСНННАНААААНСННАНСАНАНННААНННАНСНННАНН			
g4539	АНННААНННАНВНННАНННААНВАНАННННАННВАНВНННАН	g4539	АНННААНННАНСНННАНННААНСАНАННННАННСАНСНННАН			
m557	НАНННВНННАНААААНВННААНВАНАННННАННВАНВНННАН	m557	НАНННСНННАНААААНСННААНСАНАННННАННСАНСНННАН			
g3883	НАНННВНННАНААААНВНННАНВАНАННННАННВАНВНННАН	g3883	НАНННСНННАНААААНСНННАНСАНАННННАННСАНСНННАН			
g19833	НАНАНВННАНААААНВННАНВАННННАНННАВАННАННВВАН	g19833	ААААААААААААААААААААААААААААААААААААААА			
g19838	НАННАНВННАНААНВНАННВААНВННАННВААННННАВННАН	g19838	ААААААААААААААААААААААААААААААААААААААА			
m272	НАНАНВНННАНААНВНАННВААНВННАННВААННННАВННАВ	m272	AAAAAAAAAAAAAAAAAAAAAAAAAAAAAAAAAAAAAA			
g4513	НАНАНВНННАНААААНВНАНННВАААНВННАНВВААННННАВ	q4513	AAAAAAAAAAAAAAAAAAAAAAAAAAAAAAAAAAAAAA			

9. (10 points) The pairwise distances in cM between five loci are shown in Table 1.

Table 1								
	T175	C35	Т93	C66				
C35	4.2							
Т93	18.7	15.6						
C66	26.1	25.5	12.1					
Т50В	30.4	30.5	21.1	12.2				

a) Draw a map, showing the order of markers and the distances between adjacent markers.

b) The distances between markers do not appear to be additive. That is, if the map order was BCA, the BA distance is not equal to BC + CA. What is the most likely reason for this observation? Can you suggest a potential solution to this problem?

Loc	Туре	Name	RefSeq	INSDC	Size (Mb)
Nuc	Chr	1	<u>NC_009094.1</u>	<u>CM000409.1</u>	47.59
Nuc	Chr	2	<u>NC_009095.1</u>	<u>CM000410.1</u>	54.8
Nuc	Chr	3	<u>NC_009096.1</u>	<u>CM000411.1</u>	59.58
Nuc	Chr	4	<u>NC_009097.1</u>	<u>CM000412.1</u>	58.99
Nuc	Chr	5	<u>NC_009098.1</u>	<u>CM000413.1</u>	24.61
Nuc	Chr	6	<u>NC_009099.1</u>	<u>CM000414.1</u>	16.3
Nuc	Chr	7	<u>NC 009100.1</u>	<u>CM000415.1</u>	40.04
Nuc	Chr	10	<u>NC 009103.1</u>	<u>CM000416.1</u>	11.24
Nuc	Chr	11	<u>NC_009104.1</u>	<u>CM000417.1</u>	6.81
Nuc	Chr	12	<u>NC_009105.1</u>	<u>CM000418.1</u>	15.87
Nuc	Chr	14	<u>NC_009107.1</u>	<u>CM000419.1</u>	2.7
Nuc	Chr	15	<u>NC_009108.1</u>	<u>CM000420.1</u>	3.79
Nuc	Chr	17	<u>NC_009110.1</u>	<u>CM000421.1</u>	1.4
Nuc	Chr	18	<u>NC_009111.1</u>	<u>CM000422.1</u>	6.61
Nuc	Chr	20	<u>NC 009112.1</u>	<u>CM000423.1</u>	1.82
Nuc	Chr	X1	<u>NC_009114.1</u>	<u>CM000424.1</u>	45.54
Nuc	Chr	X2	<u>NC_009115.1</u>	<u>CM000425.1</u>	5.65
Nuc	Chr	X3	<u>NC_009116.1</u>	<u>CM000426.1</u>	5.95
Nuc	Chr	X5	<u>NC_009118.1</u>	<u>CM000427.1</u>	27.79
MT	Chr	MT	<u>NC_000891.1</u>	<u>X83427.1</u>	0.017019
	Un	-	<u>.</u>	-	1,558.51

10. (10 points) The accompanying table lists the lengths of chromosomes in the duck-billed platypus (Ornighorhynchus anatinus).

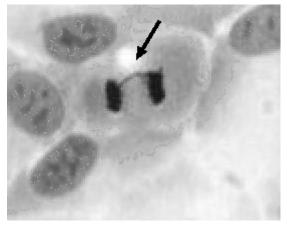
a) Using the Clark and Carbon formula, calculate the number of BAC clones needed to ensure a 99% chance of finding at least one clone for any given gene. Assume that the BAC library has an average insert size of 100 kb.

b) Suppose that you didn't care about getting a complete genomic library, but rather were only interested in getting genes from chromosome 18. (Assume flow cytometry is not an option.) Does that make any difference to your cloning strategy? Explain why or why not.

$$I = \frac{\ln(1-P)}{\ln(1-f)}$$

$$N = \frac{\ln\left(1-P\right)}{\ln\left(1-f\right)}$$

11. (10 points) The cell indicated by the arrow is in anaphase of mitosis. What is atypical about the chromosomes shown in this cell, compared to a normal mitosis? What is one possible mechanism that could explain this result?



12. (10 points) Explain one reason why eukaryotic genomes sequenced by Whole Genome Sequencing usually give incomplete sequences for most chromosomes. Illustrate your answer using one or more diagrams.